STANDARD HIGH SCHOOL – ZZANA
LINKED SCHOOLS EXAMINATION PROGRAMME

PRE-PRIMARY LEAVING EXAMINATION 2015
SOCIAL STUDIES
2 HOURS 15 MINUTES

Index No.									

Candidate's Name: …….…..……

Candidate's Signature: ……..……

School Name: ……

District :…….. ……...

FOR EXAMINER'S USE ONLY

Read the following instructions carefully:

1. This paper has **two** Section **A** and **B**.
2. Answer **all** questions. **All** answers to both Sections **A** and **B** must be written in the spaces provided.
3. **All** answers must be written using a blue or black ball-point pen or ink. Diagrams should be drawn in pencil.
4. **No** calculators are allowed in the examination room.
5. Unnecessary changes of work may lead to loss of marks.
6. Any handwriting that cannot easily be read may lead to loss of marks.
7. Do **not** fill anything in the boxes indicated **"For Examiners' Use Only"** and those inside the question paper.

Qn. No.	Marks	Examiner's No.
1 – 9		
10 – 20		
21 – 29		
30 – 38		
39 – 42		
43 – 44		
45 – 46		
47 – 49		
50– 51		
52– 53		
54 - 55		
TOTAL		

Turn Over

SECTION A

1. Crop pest is a problem to many farmers in Uganda. Give any one way a farmer can control this problem.

_____

2. Why is Oldovai George important in the history of East Africa?

_____

3. State any one way in which good governance is practiced in the community.

_____

4. Give one method which was used by the French to extend their rule in West Africa.

_____

5. Why is subsistence farming a common practice in Uganda?

_____

6. How did the formation of South Sudan as an independent state affect its imports and export trade?

_____

7. What is the main cause of swamp drainage around urban areas?

_____

8. Give any one factor that has favoured industrial development in Kampala Industrial area.

_____

9. Mention one human activity which causes the number of tree species to reduce in forest reserves.

_____

10. Why do trees in desert areas have hard barks?

_____

11. Give the main reason why the Banyoro staged the Nyangire rebellion.

_____

12. Name any one group of people who use the Uganda National Constitution in their work.

_____

13. How important is rain gauge to a farmer?

_____

14. Compare the mining of petroleum oil in Libya to that of Nigeria.

_____

15. Which factor enables some Bantu tribes like Baganda to form kingdoms?

_____

16. What is the main work of the East African Legislative Council Assembly (EALA)?

_____

17. Suggest one way in which the government of Uganda can encourage farmers to grow more cash crops.

_____

18. Give one way in which mountains modify the climate of an area.

_____

19. Give any one economic advantage Libya has because of low population.

_____

20. In which way is River Nile important in the Gezira irrigation scheme?

_____

21.

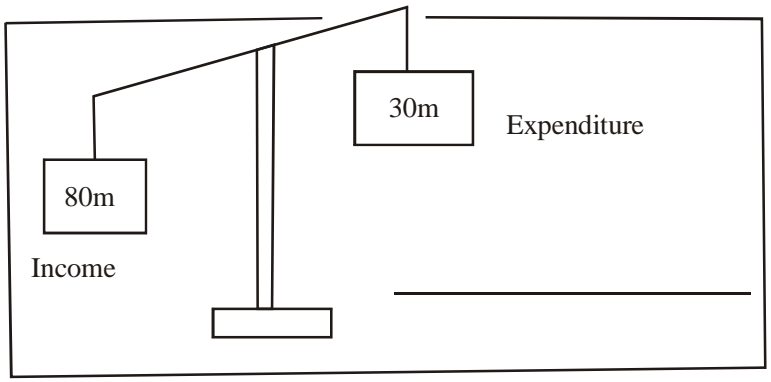

Name the type of budget shown in the diagram below.

22. How important is a By-law to the community?

_____

23. What role did HM Stanley play in the coming of the Missionaries to Buganda?

_____

24. State one reason for which the Uganda National Flag is taken by a sport's team for International games.

_____

25. Give any one way the people of Kenya demanded for Independence.

_____

26. How important are camels to the people who live in Sahara Desert?

_____

27. Mention any one advantage Kenya has because of having a coast line.

_____

28. Why is transport an important factor when establishing an industry?

_____

29. Mention any one advantage of creating many districts in a country.

_____

30. How is Kampala important to East African Development Bank?

_____

31. Give one way in which Uganda benefits by being a member of a common market.

_____

32. How has the government improved transport and communication in areas of Kabale and Bundibugyo?

_____

33. Which climatic zone is well known for rearing Merino sheep in Africa?

_____

34. Why did some communities collaborate with the colonialists?

_____

35. What is a Referendum?

_____

For each of the question 36 – 39 answer Either the Christian OR the Islamic question but not both in a number.

36. Either: a) Mention any one way in which Jesus showed loved to people

_____

OR: Mention one way in which Prophet Mohammed showed love to people.

_____

37. Either: In which way does God communicate to his people?

_____

OR: In which way does Allah communicate to his people?

_____

38. Either: Who was the first Christian Martyr according to the Bible?

_____

OR: Who was the first Mulsim Martyr according to Islam?

_____

39. Either: Name the Angel who brought the good news to Mary that she would be the mother of Jesus.

_____

OR: Name the Angel who used to bring revelations to Prophet Muhammed.

_____

BOTH

40. Give one difference between Christianity and Islam.

_____

SECTION B (60 MARKS)

Section B has 15 questions 60, Marks

41. a) Which mineral is mainly extracted from Sukuru hills in Tororo?

_____

b) Give two reasons why Uganda has not fully benefited from her mineral resources.

_____

_____

c) In which way can the people of Tororo benefit from the mining activity?

_____

42. a) Give one reason why the government of Uganda is extending Hydro electricity to rural areas.

_____

b) Mention any two challenges faced by government when providing social services.

_____

_____

c) In which way has the government helped to improve service delivery in Uganda?

_____

43.

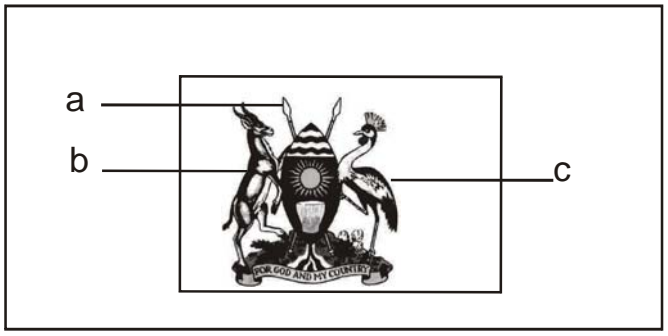

<u>Study the figure below and answer the questions that follow.</u>

a) Explain the meaning of symbols marked a – c

_____

b) Why would you say that agriculture is Uganda's main economic activity after studying the diagram above?

_____

44. a) Give the meaning of the word Barter Trade.

_____

b) State the disadvantages of Barter Trade.

_____

c) Why should Uganda trade with South Sudan?

_____

45.

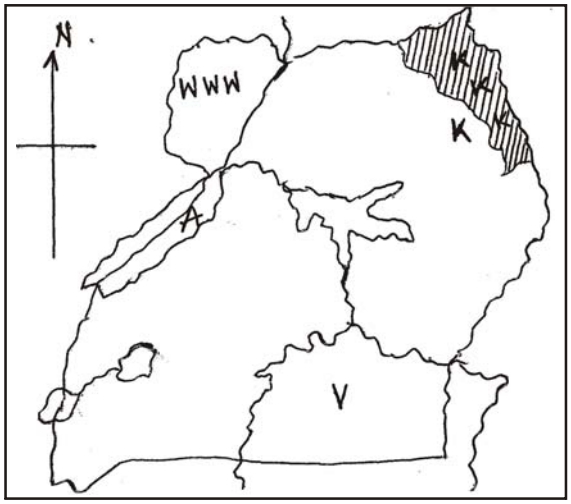

<u>Study the map of Uganda given below to answer the questions that follow</u>

a) How is climate in region K K K described?

_____

b) Name the cash crop grown in region W W W.

_____

c) How were lake V and A formed?

_____

d) Locate the position of mountain Mufumbiro on the map above.

_____

46. a) What is the main duty of the Legislature in Uganda?

_____

b) Mention two ways how one can become a Member of Parliament in Uganda.

_____

_____

c) Under which condition can one lose his position as Member of Parliament in Uganda?

_____

47. a) Name any two tourists attraction in Kalangala District.

_____

_____

b) Why tourism is called an invisible export?

_____

c) State any one way how Kalangala District can promote tourism.

_____

48. a) What was Apartheid policy as practiced in South Africa?

_____

b) State any one way in which Apartheid was practiced in South Africa.

_____

c) Name the largest Bantustan during the Apartheid period in South Africa.

_____

d) Give one way Nelson Mandel fought against Apartheid in South Africa.

_____

49.

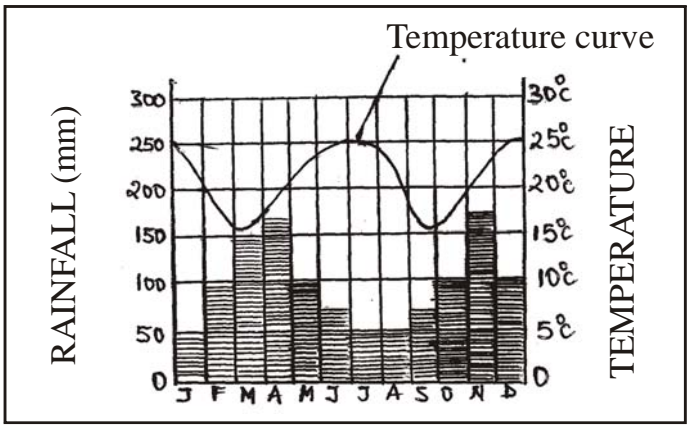

The graph below shows average monthly rainfall and temperature recorded at a district in Uganda. Study it carefully and use it to answer questions.

a) During which month was average temperature lowest?

_____

b) During which month was the highest increase in average rainfall recorded?

_____

c) Calculate the rainfall range.

_____

d) Name one cash crop that can grow very well in the climate region above.

_____

50. a) State one way in which feeder roads are important to farmers.

_____

b) Give two advantages of road transport over water transport.

_____

_____

c) Mention one reason why road accidents are common.

_____

FOR EACH OF THE QUESTIONS 51 – 54 ANSWER EITHER THE CHRISTIAN OR ISLAMIC QUESTIONS BUT NOT BOTH

51. Either: a) How important is fasting to Christians?

_____

b) What term is used to mean the fasting period to Christians?

_____

c) Which day:

i) Marks the beginning of fasting to Christians?

_____

ii) Marks the end of fasting to Christians?

_____

OR: a) How helpful is fasting to a Muslim?

_____

b) What term is used to mean the period in which Muslims fast?

_____

c) Mention any two groups of people who can be excused fasting?

_____

_____

52. a) Either: a) What is a parable?

_____

b) Mention any one parable that was used by Jesus.

_____

c) Why did Jesus use parables during his teaching?

_____

d) In which part of the Bible do we find the parables that were used by Jesus?

_____

OR a) What is Hadith?

_____

b) Give any two importance of Hadith to the Muslim believers.

_____

_____

c) According to Hadith what punishment can be given to a person who has committed adultery?

_____

53. a) What is the importance of Namugongo in Christian faith?

_____

b) Which King of Buganda ordered the killing of the Uganda Martyrs?

_____

c) Apart from Namugongo, name any other place where the Christian converts were killed in Uganda.

_____

d) Mention any way in which the Christian converts suffered.

_____

OR: a) What is the importance of Mecca in the Islamic faith?

_____

b) Give any one reason why Muslims perform Hajj.

_____

c) Apart from Mecca, name any other place visited by Muslims during Hajj.

_____

d) Name any one condition that one should fulfill during Hajj.

_____

54. Either: a) What is voluntary service?

_____

b) Mention three relief organizations that provide voluntary services in Uganda today.

_____

_____

_____

OR: a) What is a voluntary service?

_____

b) Mention three relief organizations that provide voluntary services in Uganda today.

_____

_____

_____

55. **FOR BOTH:**

a) While in full ATR

_____

b) Give three beliefs of ATR believers.

_____

_____

_____